Name:_____

Counting 11-15

Count the number of each item and write the number in the box.

1.

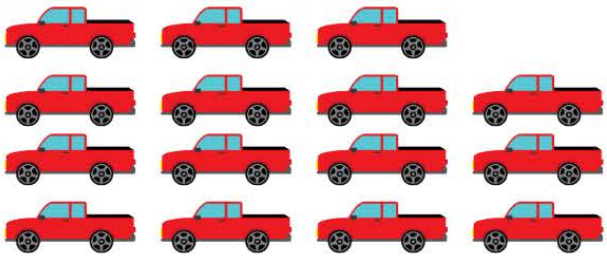

2.

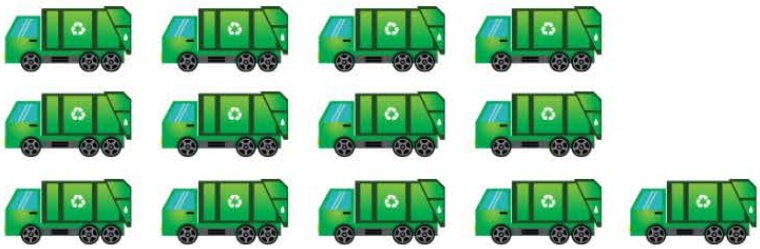

3.

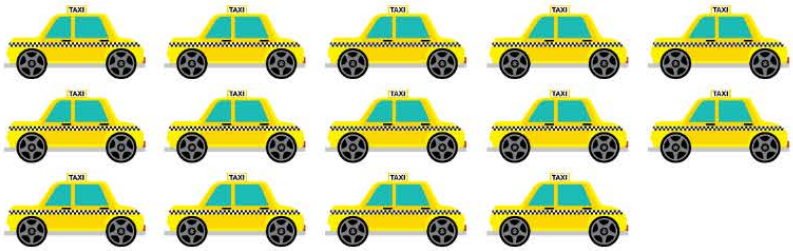

4.

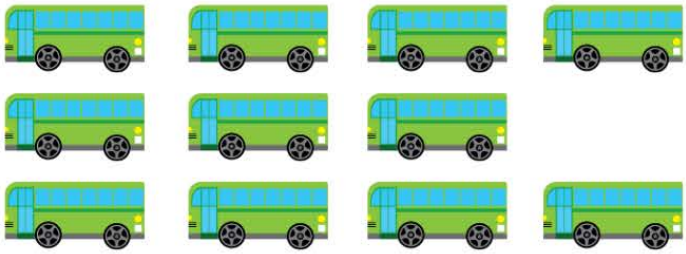

5.

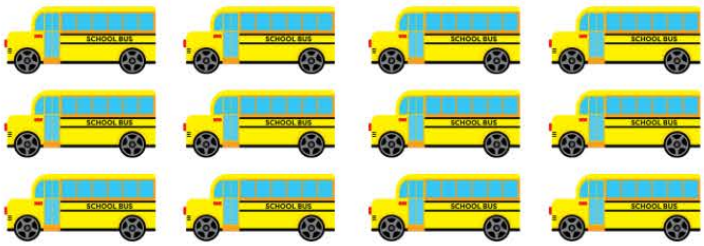